Activity 2.4 JP – Survey – How we come to school

1. Using the table below, survey other students about how they travel to school and tally your findings for a total in each category.

		total
walk		
bike		
bus		
car		
train		
other		

2. What was the most popular mode of transport?

_____

Activity 2.4 JP – Survey – How we come to school (continued)

3. How did you travel to school?

_____

_____

_____

4.

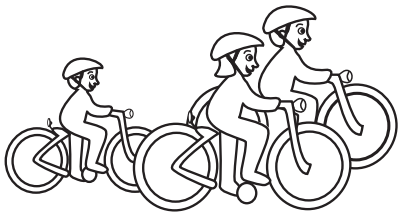

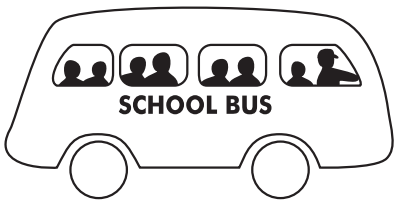

Why do people come to school in different ways?
   Write down three reasons.

   • _____

   _____

   • _____

   _____

   • _____

   _____